Fractions of a Set

Name: _____ Class: _____

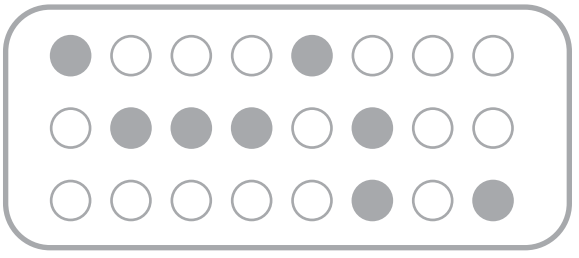

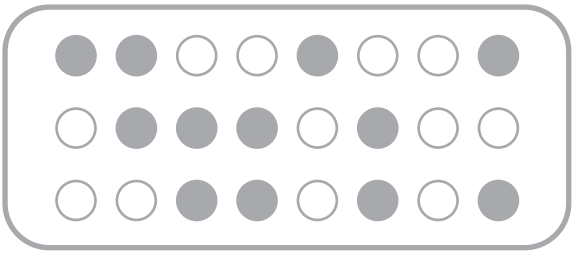

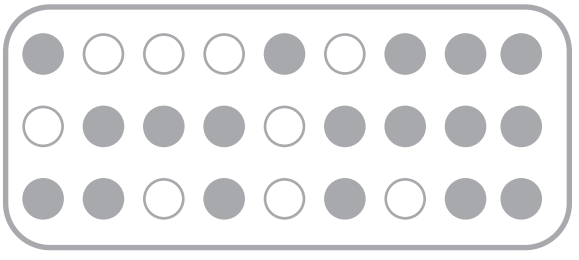

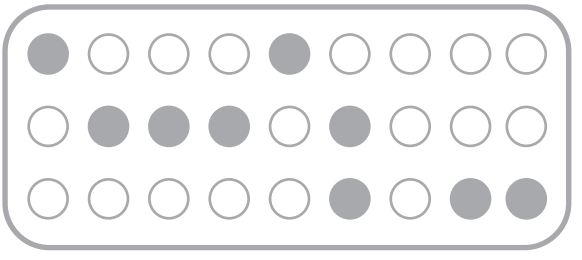

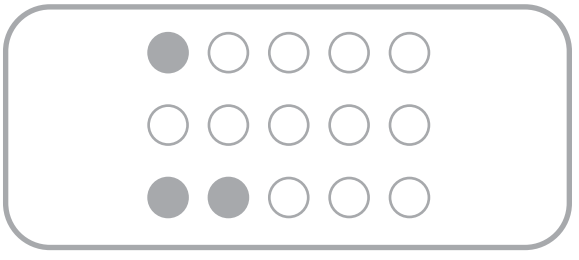

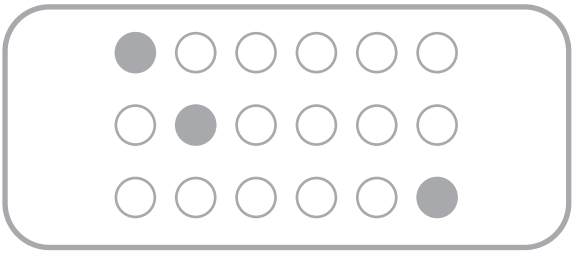

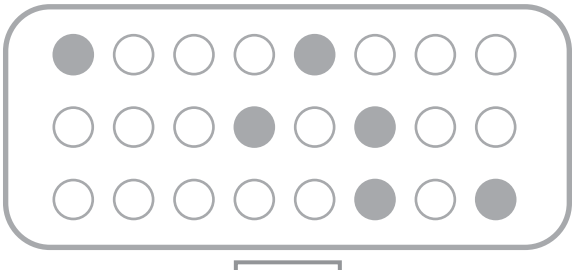

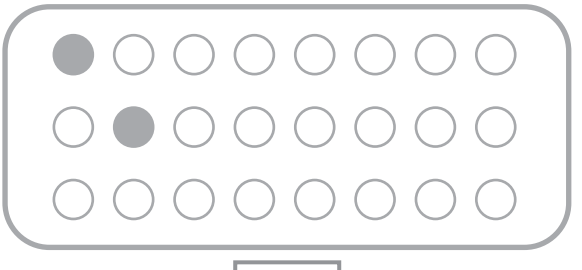

What fraction of each set is shaded?

copyright: www.mathinenglish.com

Answers

What fraction of each set is shaded?

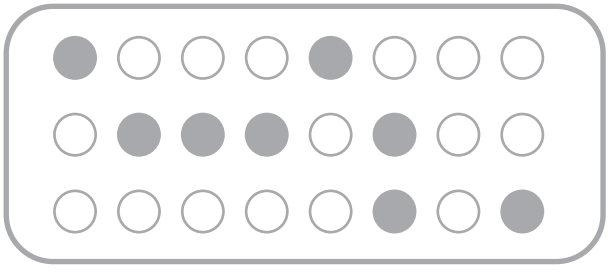

$\frac{1}{3}$

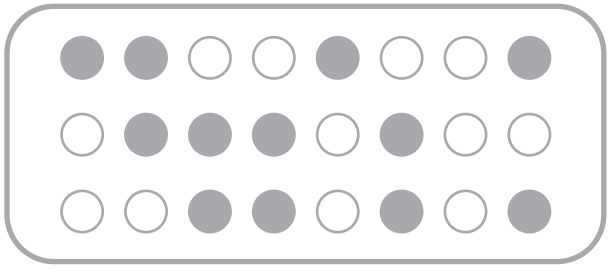

$\frac{1}{2}$

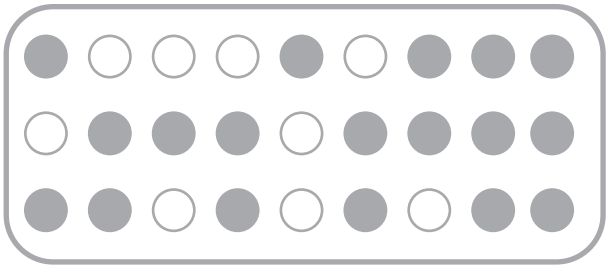

$\frac{2}{3}$

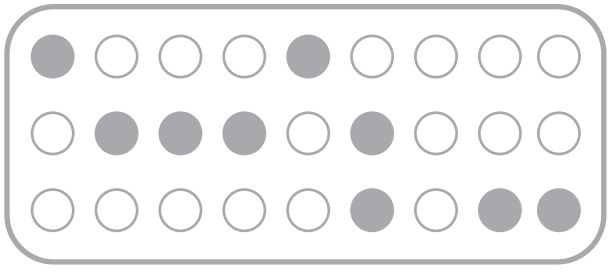

$\frac{1}{3}$

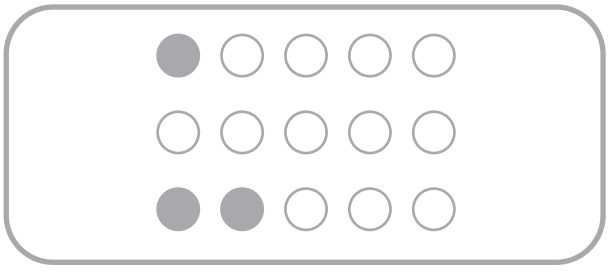

$\frac{1}{5}$

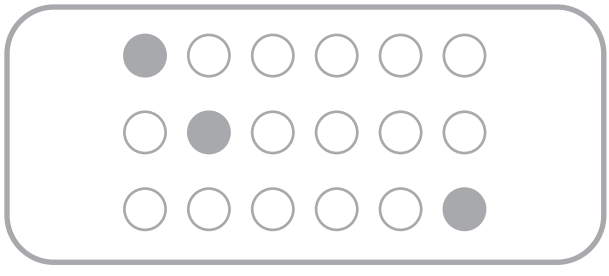

$\frac{1}{6}$

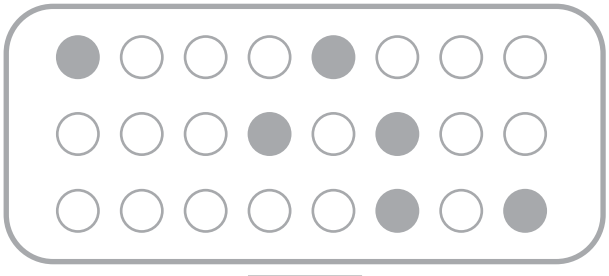

$\frac{1}{4}$

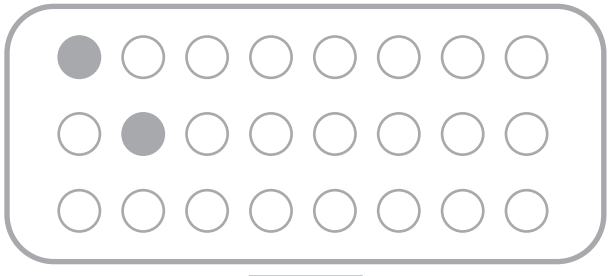

$\frac{1}{12}$

copyright: www.mathinenglish.com